LA SUCCESSIONE DEGLI AVVENIMENTI

1

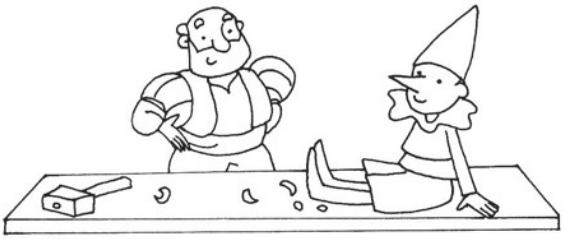

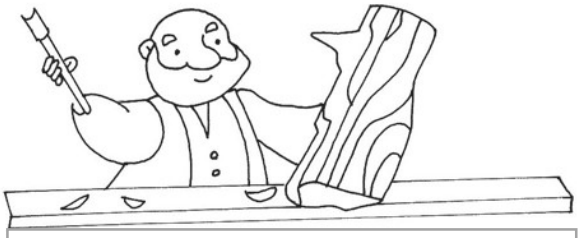

Scrivi PRIMA • DOPO.

2

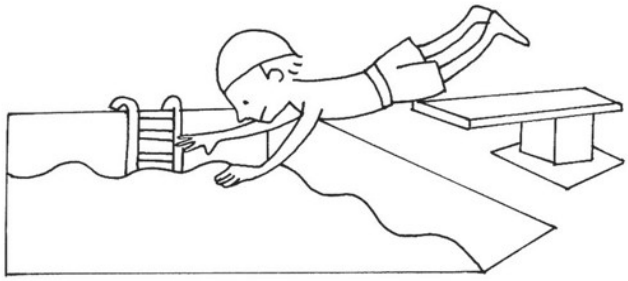

Disegna che cosa è successo DOPO.

3

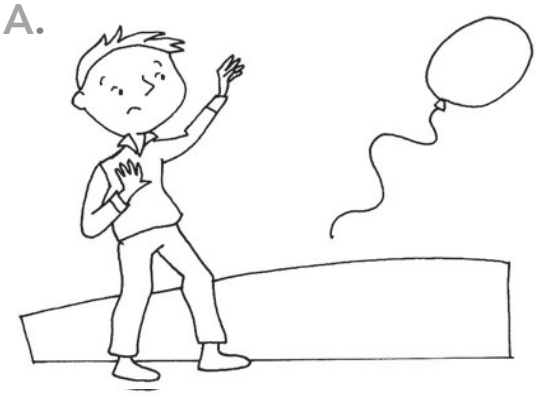

Disegna che cosa è successo PRIMA.

4

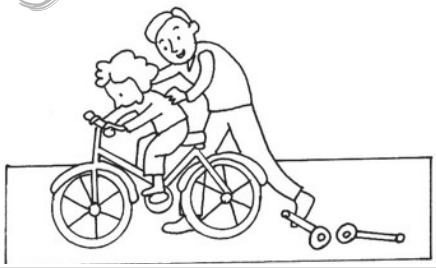

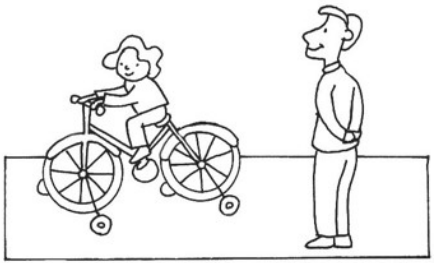

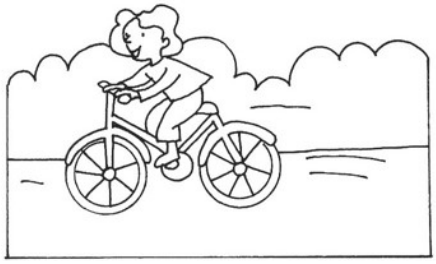

Scrivi PRIMA • DOPO • INFINE.

LA SUCCESSIONE DEGLI AVVENIMENTI

5

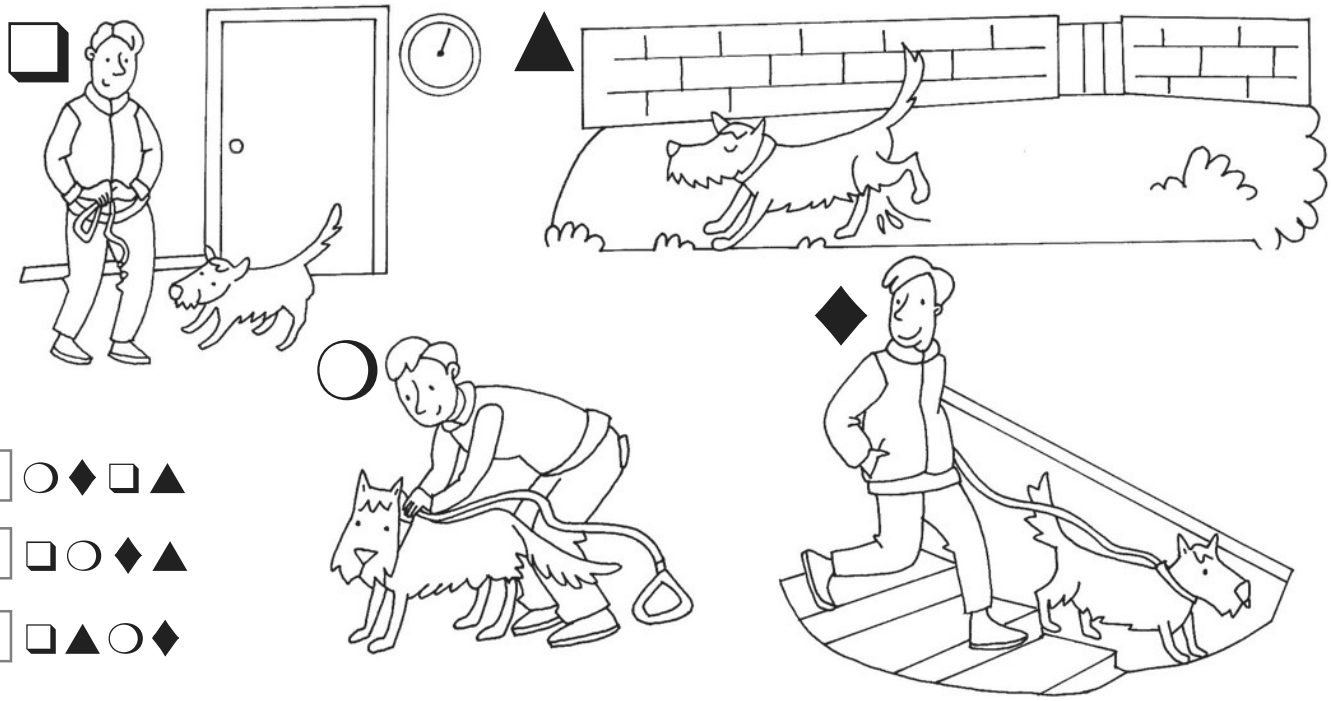

Segna con una X l'ordine giusto delle sequenze.

☐ ❍ ◆ ❑ ▲

☐ ❑ ❍ ◆ ▲

☐ ❑ ▲ ❍ ◆

6

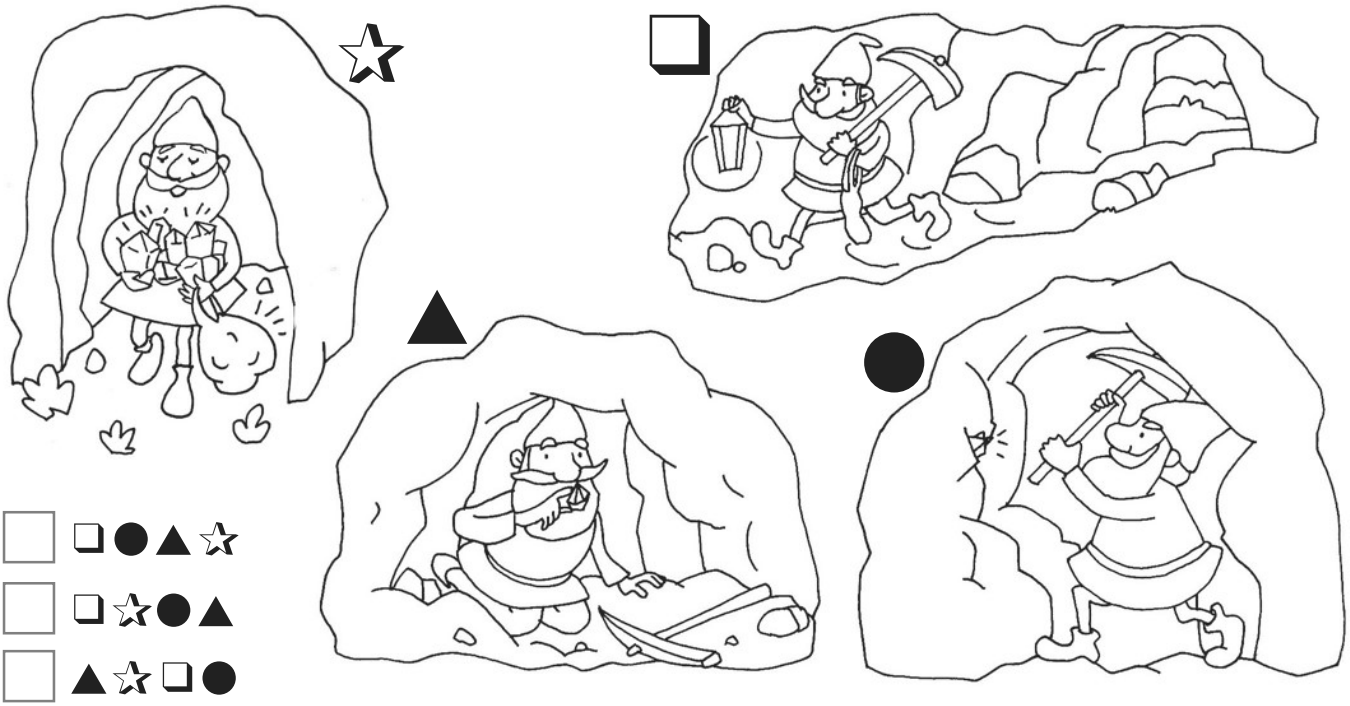

Segna con una X l'ordine giusto delle sequenze.

☐ ❑ ● ▲ ☆

☐ ❑ ☆ ● ▲

☐ ▲ ☆ ❑ ●

LA DURATA DEGLI AVVENIMENTI

Segna con una X quanto dura l'azione.

1

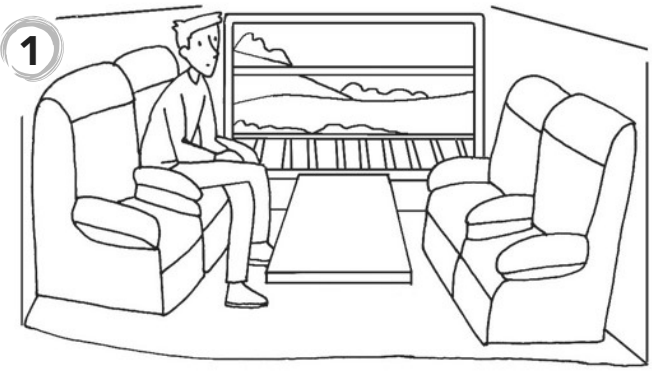

☐ TANTO TEMPO
☐ POCO TEMPO

2

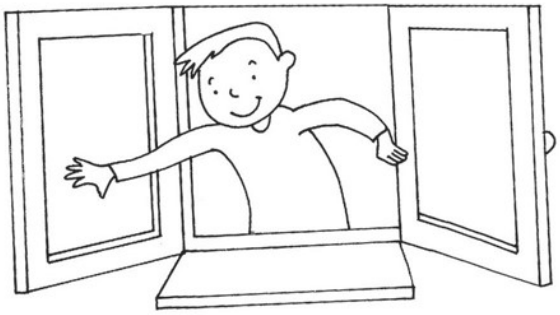

☐ TANTO TEMPO
☐ POCO TEMPO

3

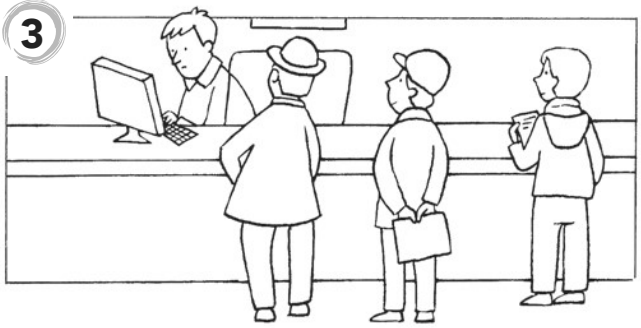

☐ TANTO TEMPO
☐ POCO TEMPO

4

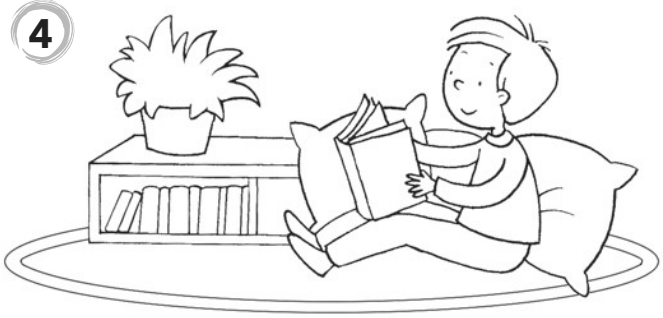

☐ TANTO TEMPO
☐ POCO TEMPO

5

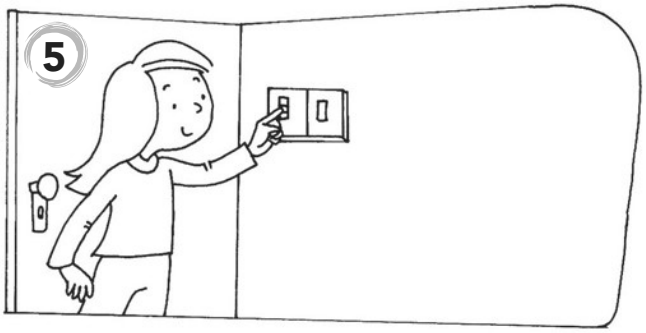

☐ TANTO TEMPO
☐ POCO TEMPO

6

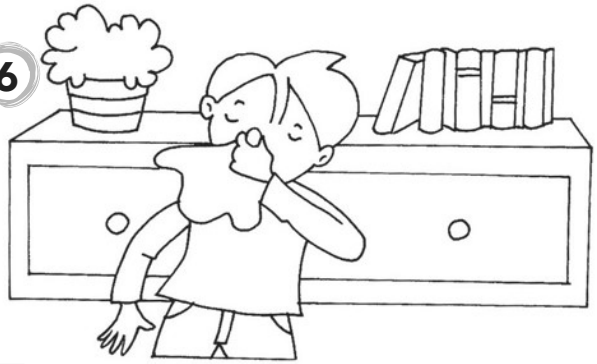

☐ TANTO TEMPO
☐ POCO TEMPO